Number Bonds to 20

Can you find the missing number bond to make 20?

5

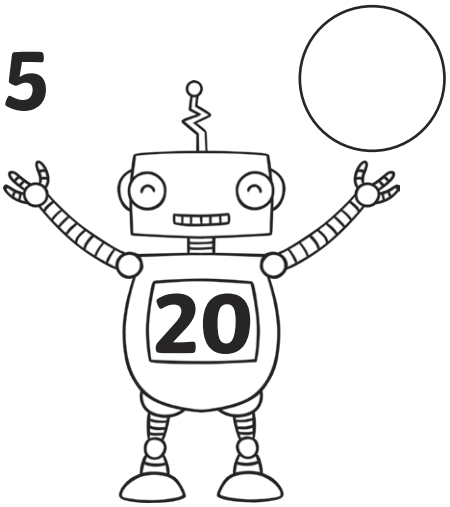

13

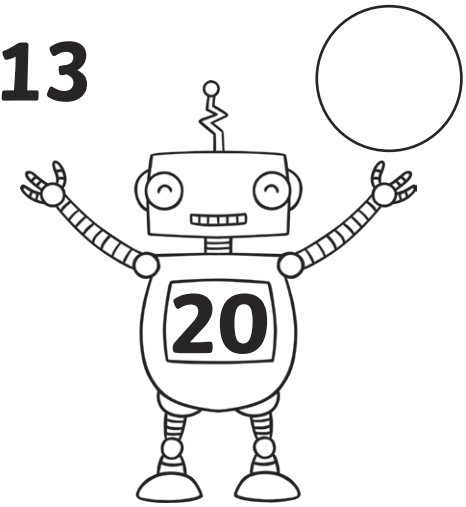

10

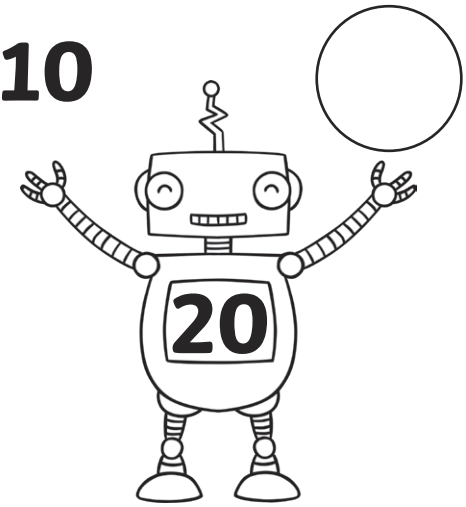

14

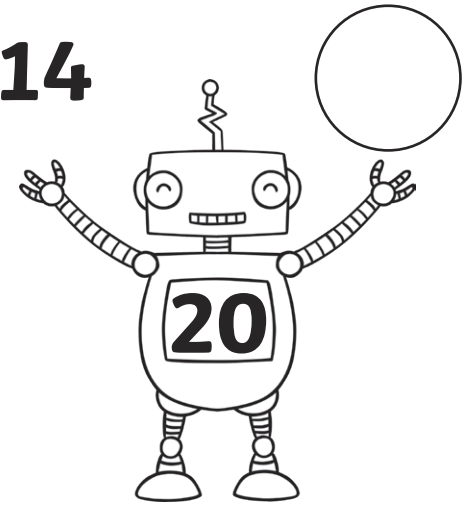

3

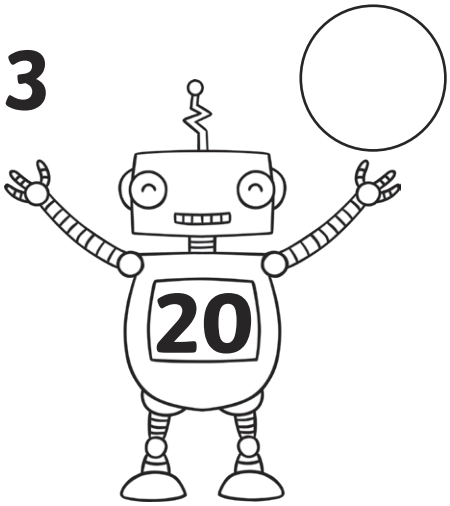

19

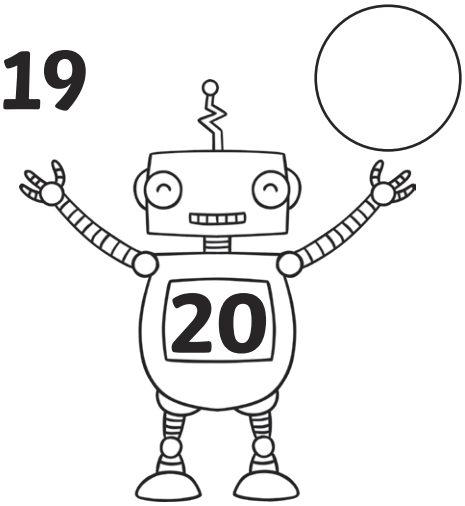

6

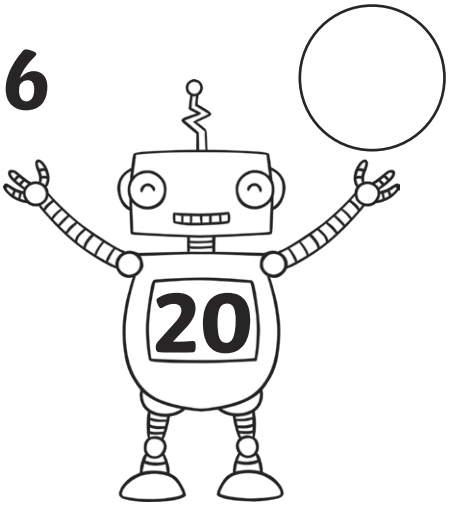

16

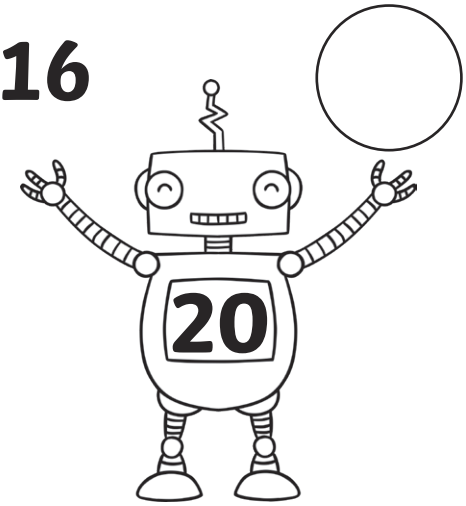

8

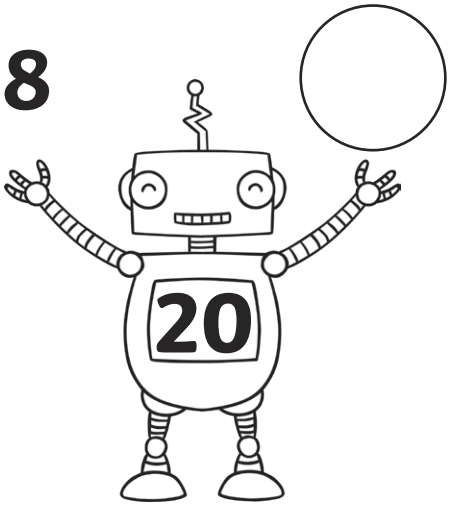

Number Bonds **Answers**

5 15

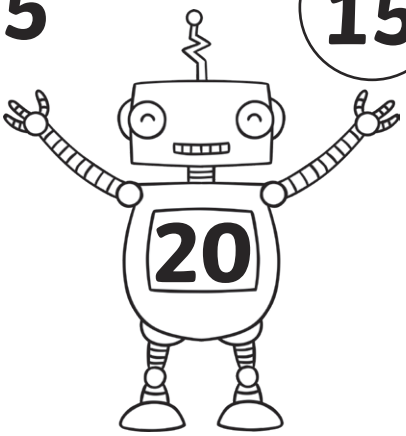

13 7

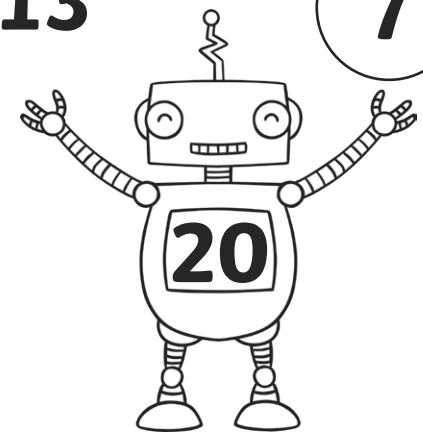

10 10

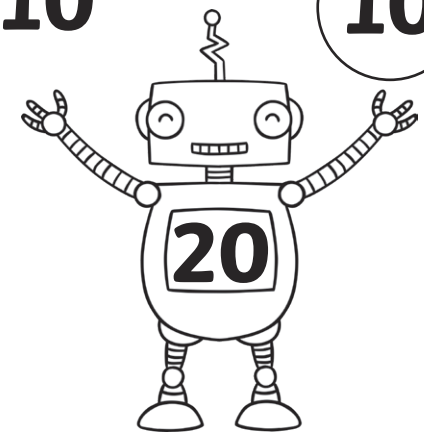

14 6

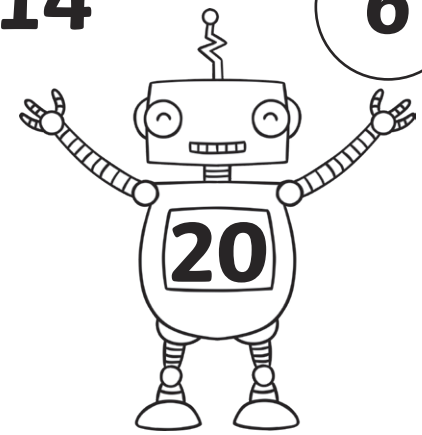

3 17

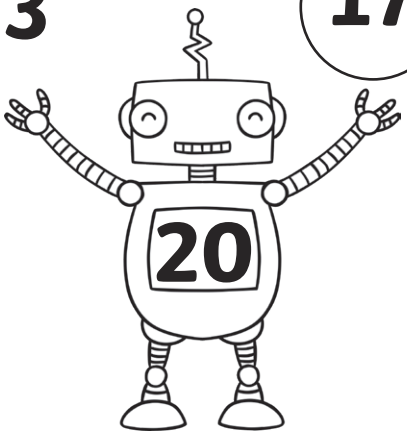

19 1

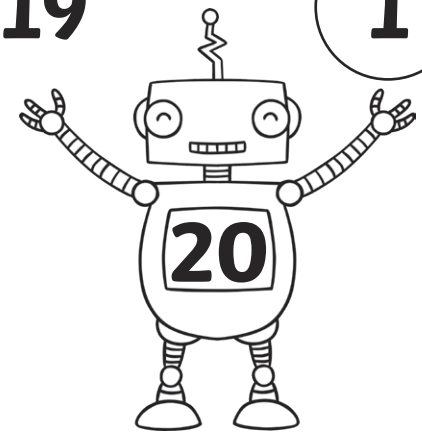

6 14

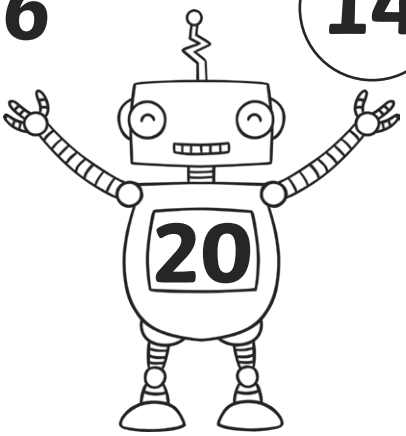

16 4

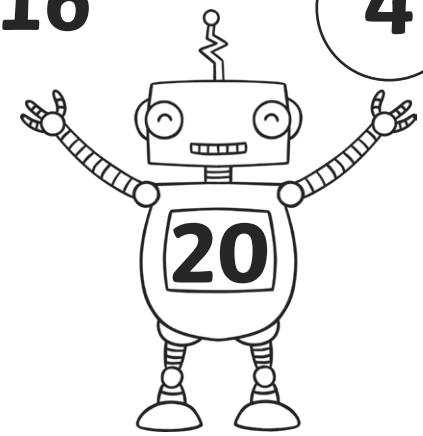

8 12

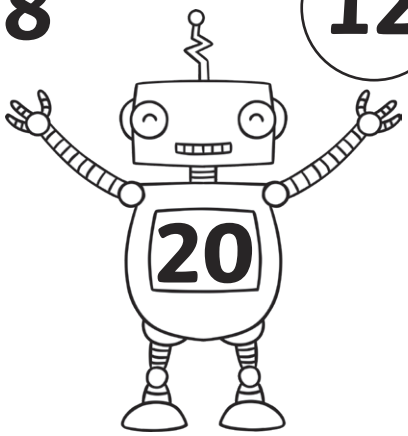